Numeracy Monday 4th May

Watch the video clip 'Sesame Street - Long and short' on YouTube.

Then label the pictures by length using the vocabulary long and short.

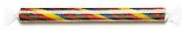	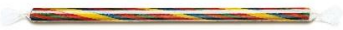
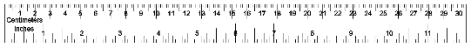	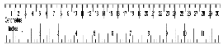
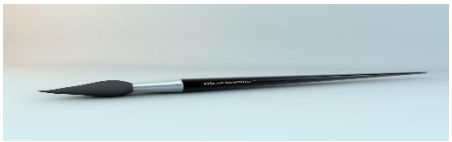	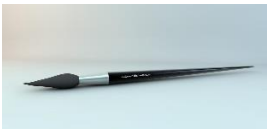
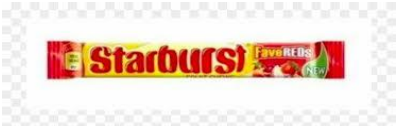	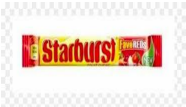

Numeracy Tuesday 5th May

Watch the video clip 'Sesame Street – Ernie's Heavy and Light Game' on YouTube.

Then label the pictures by weight using the vocabulary heavy and light.

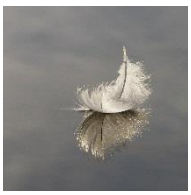	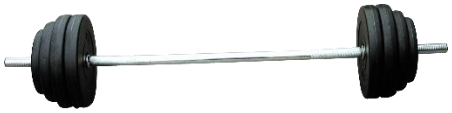
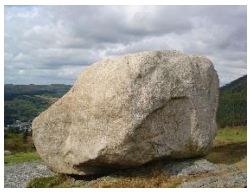	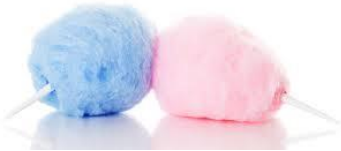
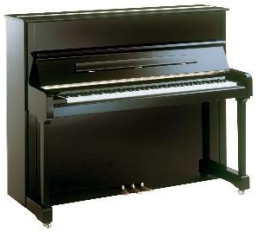	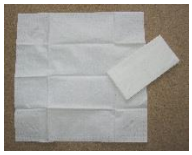

Numeracy Wednesday 6th May

Watch the video clip 'Sesame Street: Elmo & Zoe Show Full and Empty | #ThrowbackThursday' on YouTube.

Then label the pictures using the vocabulary full and empty.

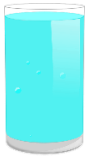	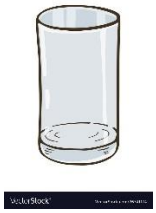
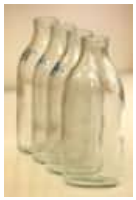	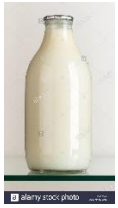
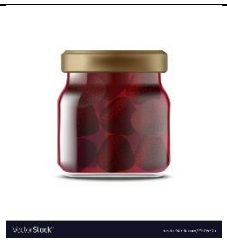	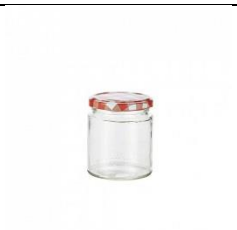
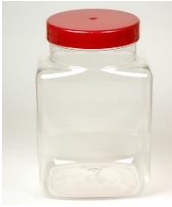	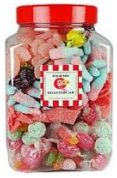

Numeracy Thursday 7th May

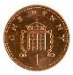

This is a 1p coin:

Can you draw the correct number of 1p coins to match these items from the shop?

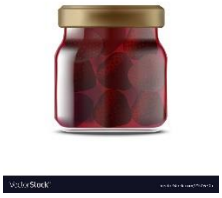	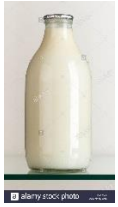
6p	*2p*
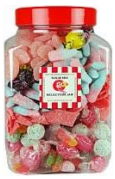	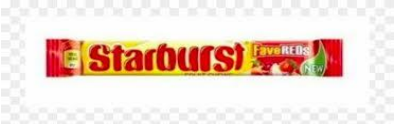
10p	*7p*
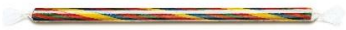	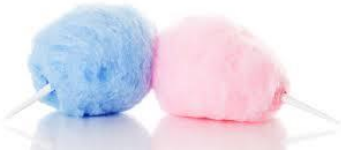
4p	*8p*

Numeracy Friday 8th May

This is a 1p coin:

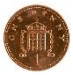

Can you count the 1p coins and write how much each item in the shop costs?

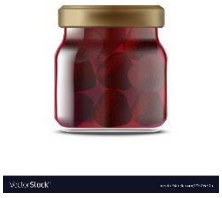	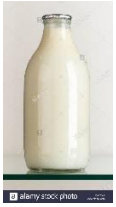
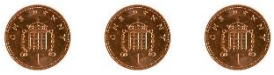	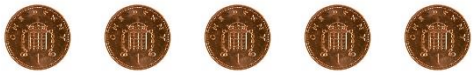
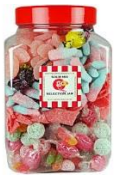	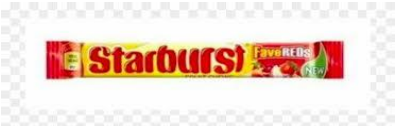
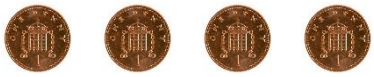	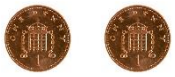
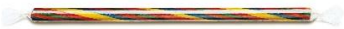	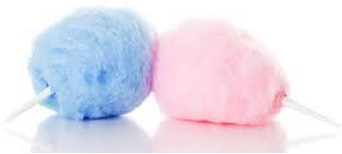
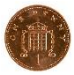	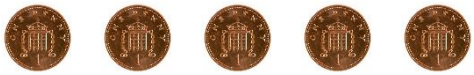